WS 45: Modes III **Name _____**

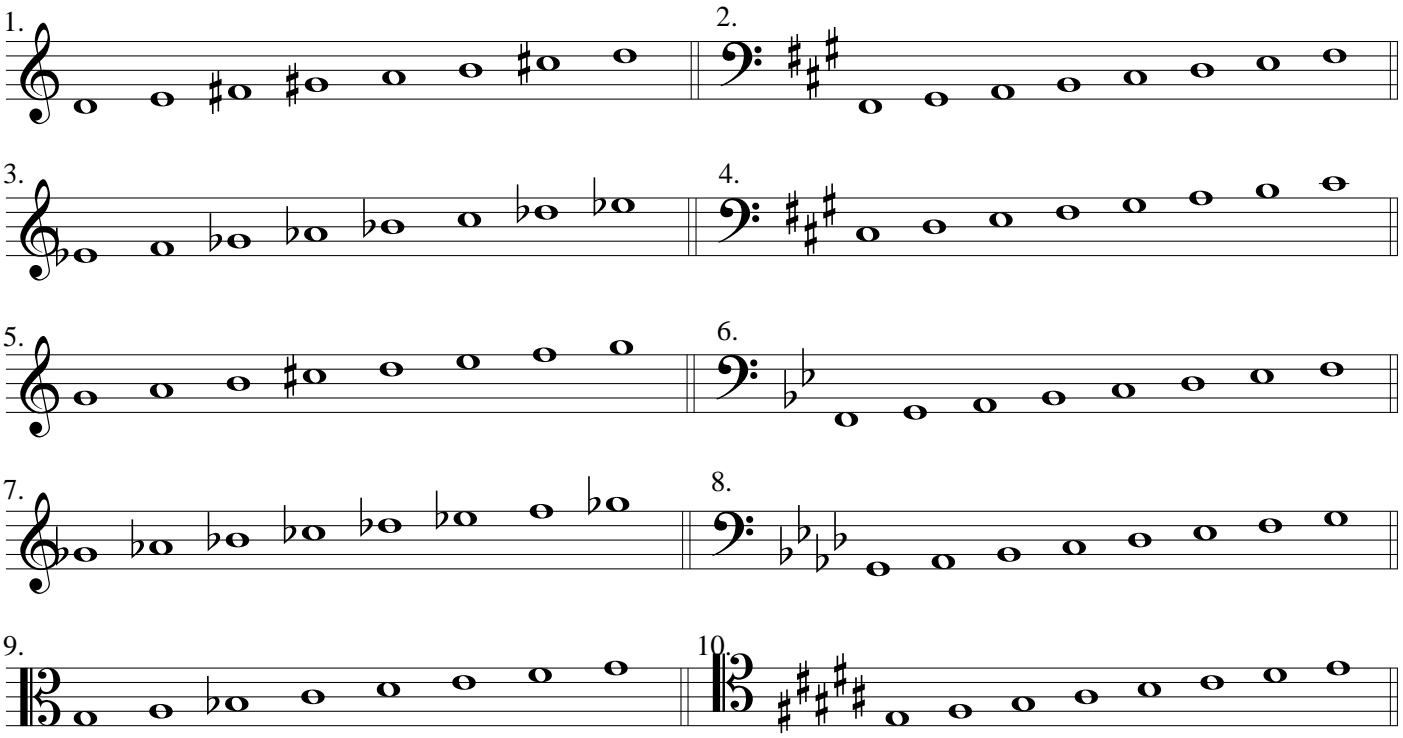

A. Identify the following scales as one of the modes (Dorian, Phrygian, Lydian, Mixolydian, Ionian, Aeolian, Locrian) or *none* of the above.

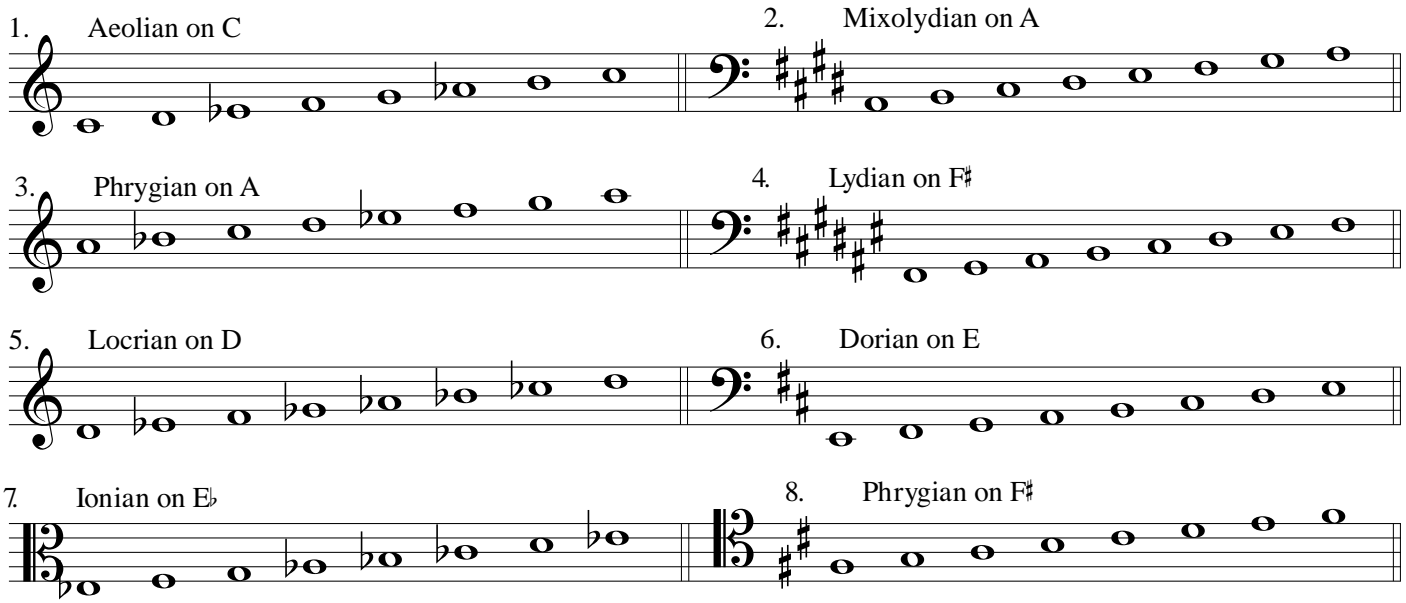

B. Error detection. Indicate which scales or modes are spelled incorrectly by drawing a line through each incorrect note.